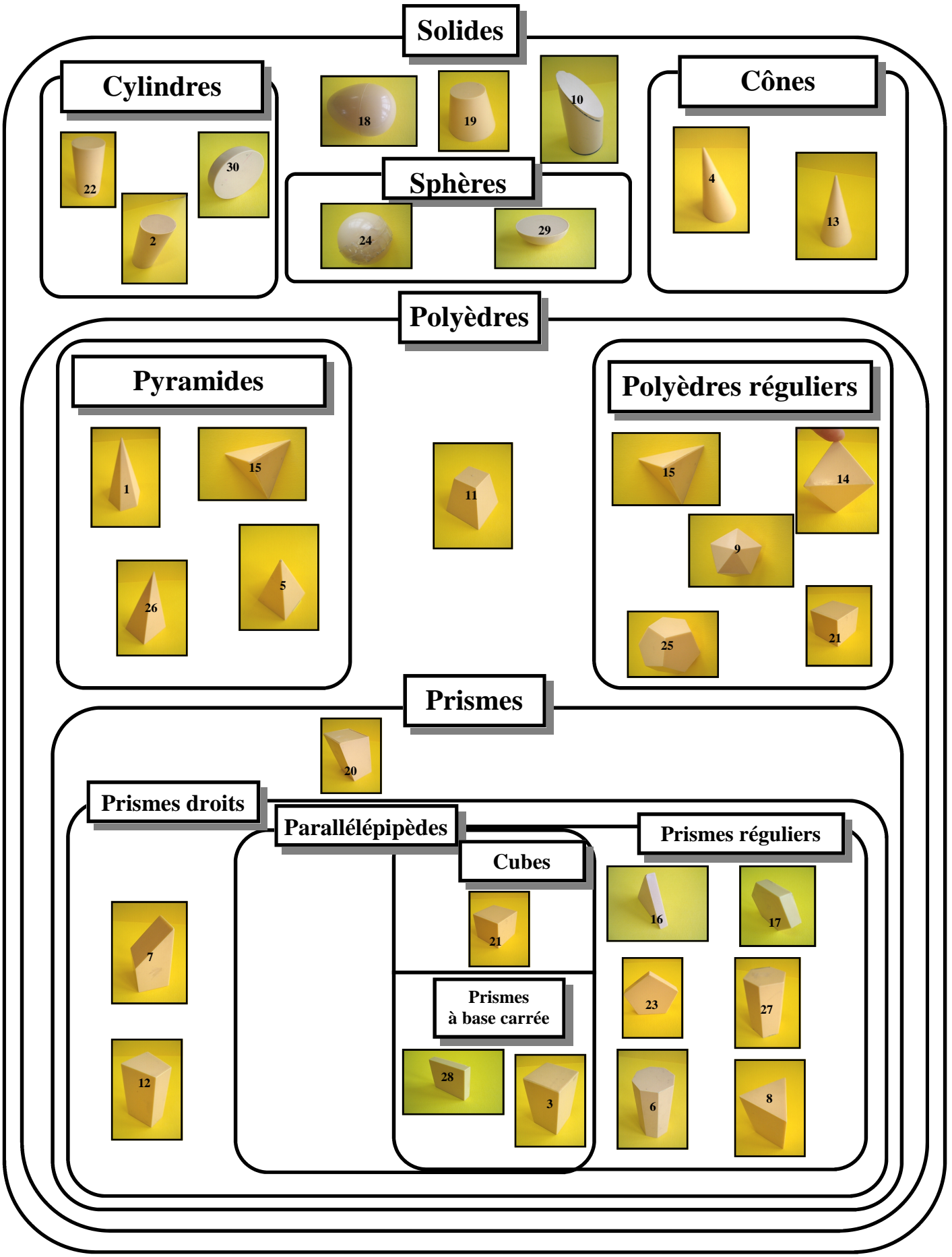

Découpe les photos des solides et place-les dans les ensembles, à leur place respective .

N.B. : le cube n° 21 est à placer 2 x , de même pour le tétraèdre n° 15.

Complète ensuite les feuilles 8 et 9 en donnant pour chaque solide le nom le plus précis posssible.

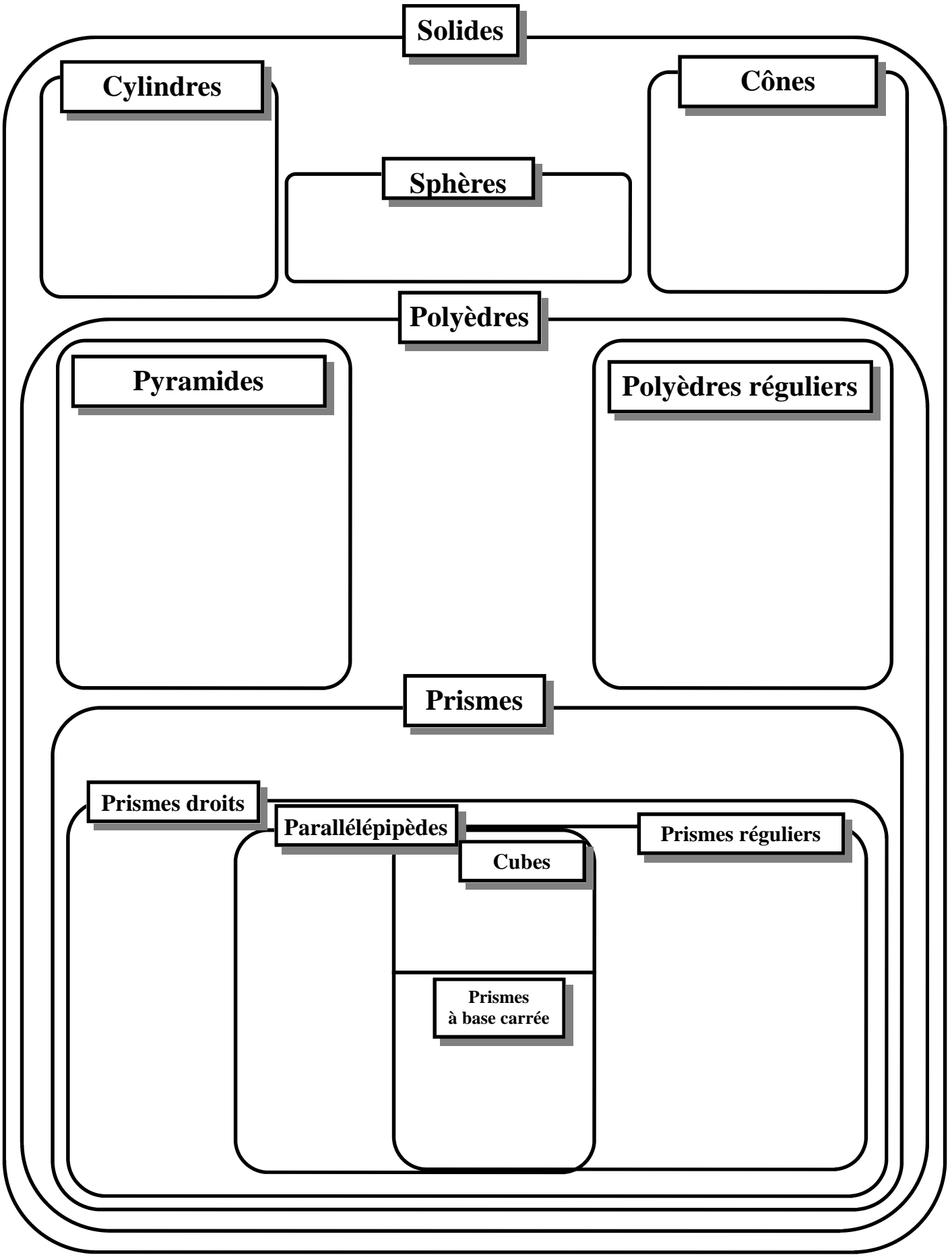

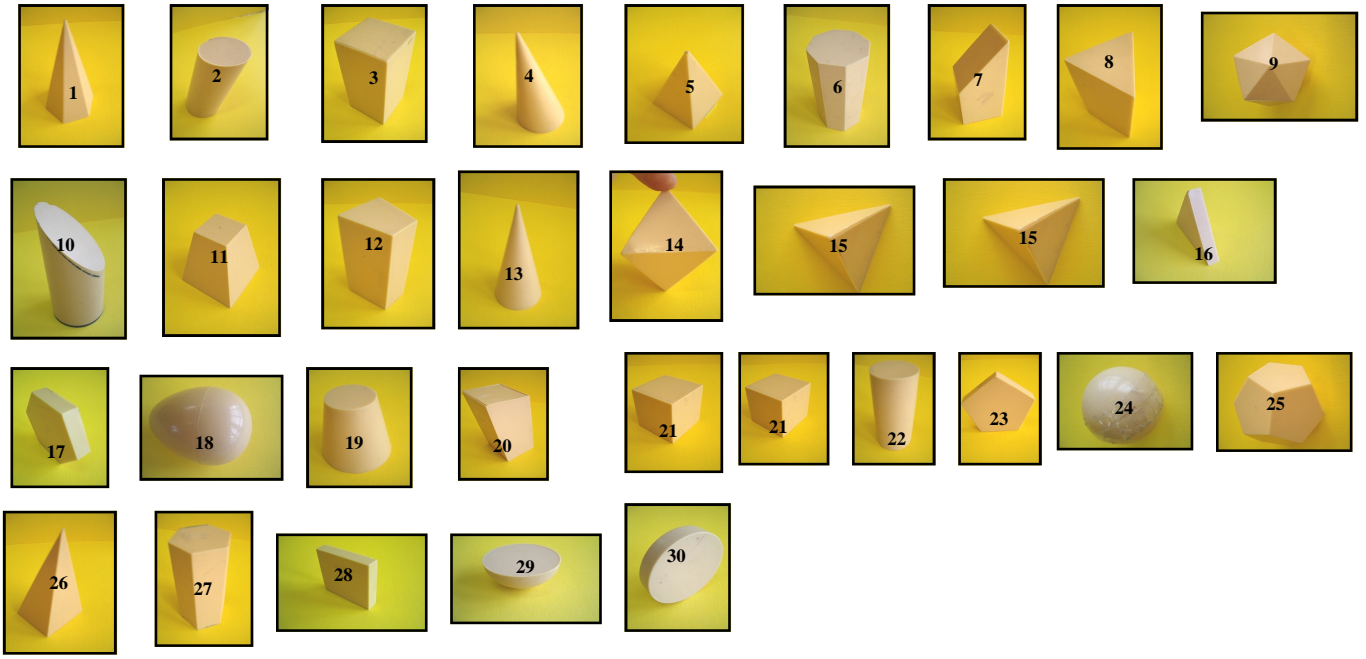

Découpe les photos des solides et place-les dans les ensembles, à leur place respective .

N.B. : le cube n° 21 est à placer 2 x , de même pour le tétraèdre n° 15.

Complète ensuite les feuilles 8 et 9 en donnant pour chaque solide le nom le plus précis posssible.

1
2
3
4
5
6
7
8
9
10
11
12
13
14
15
15
16
17
18
19
20
21
21
22
23
24
25
26
27
28
29
30

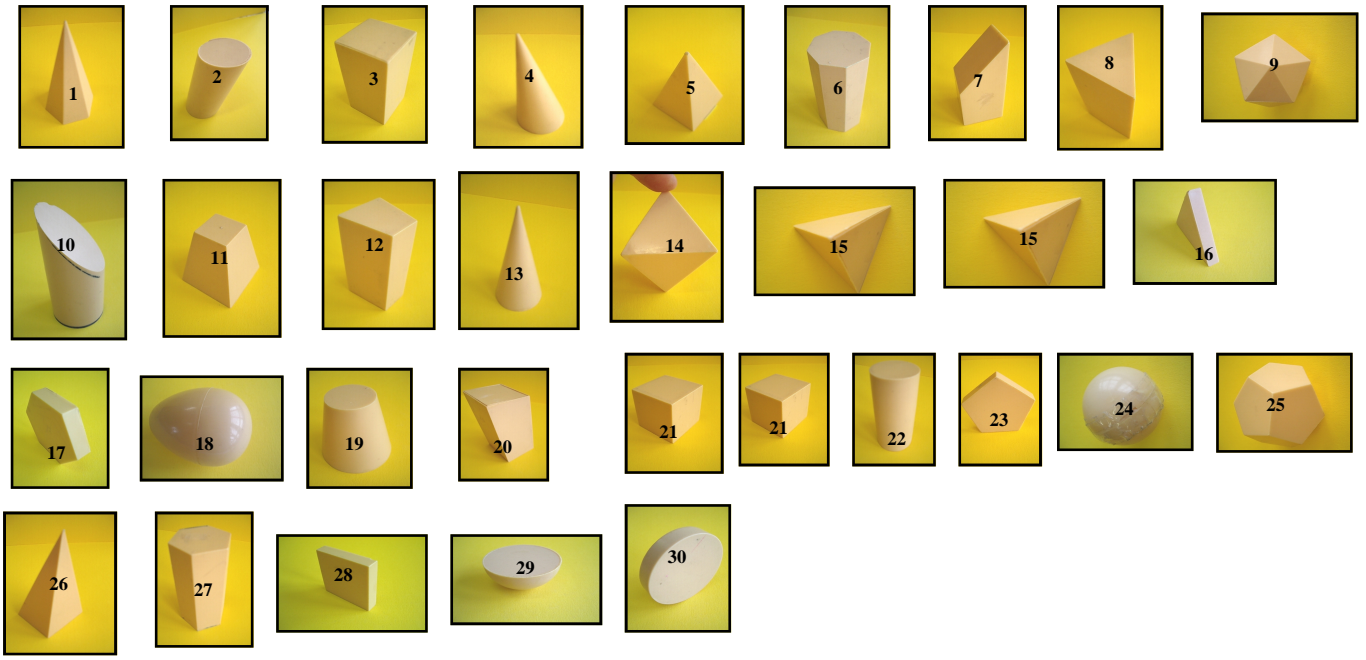
1
2
3
4
5
6
7
8
9
10
11
12
13
14
15
15
16
17
18
19
20
21
21
22
23
24
25
26
27
28
29
30

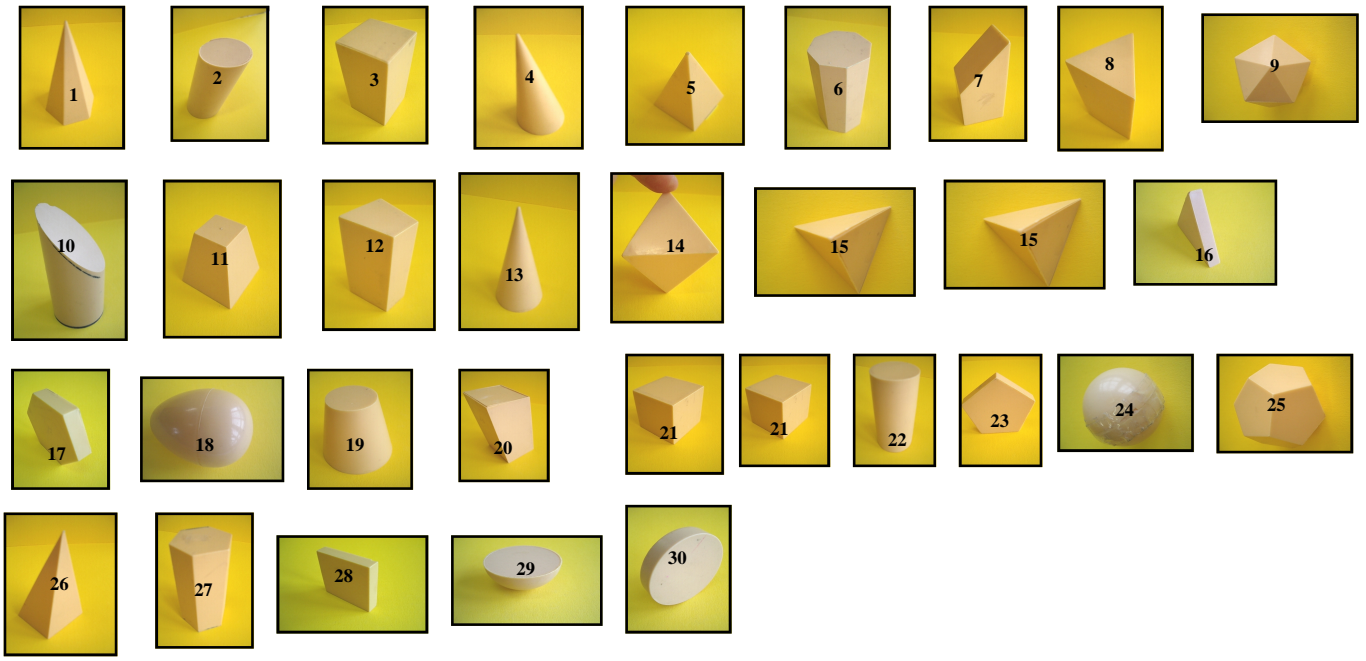
1
2
3
4
5
6
7
8
9
10
11
12
13
14
15
15
16
17
18
19
20
21
21
22
23
24
25
26
27
28
29
30

Pyramide hexagonale

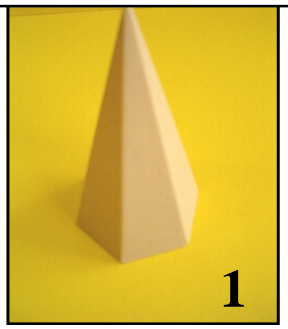

Cylindre

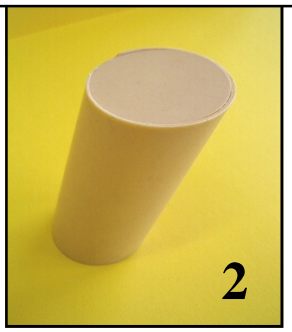

Prisme à base carrée

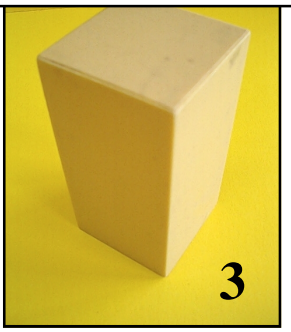

Cône

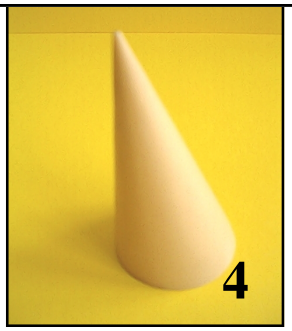

Pyramide triangulaire

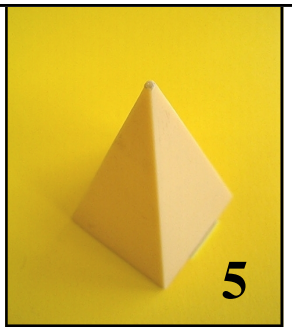

Prisme régulier octogonal

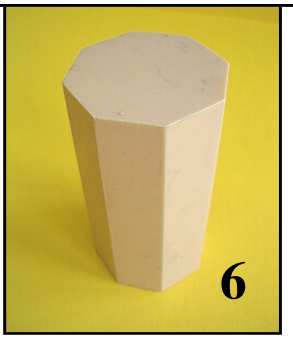

Prisme droit

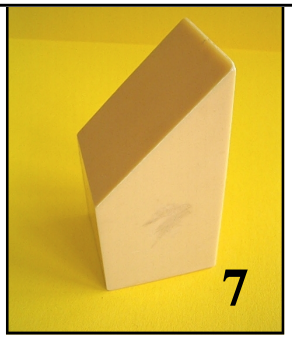

Prisme régulier tr. équilatéral

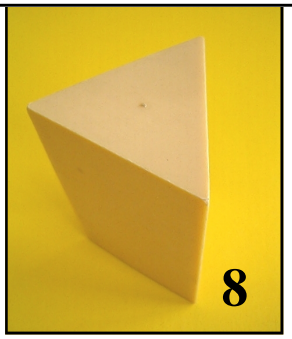

Icosaèdre

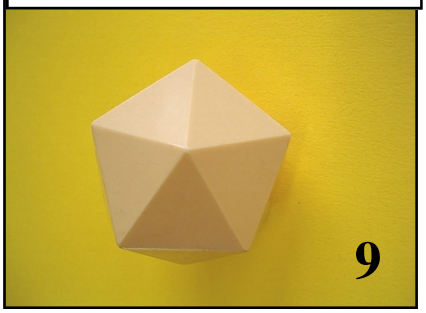

Solide ou non polyèdre

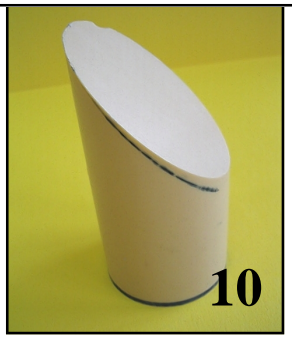

Polyèdre

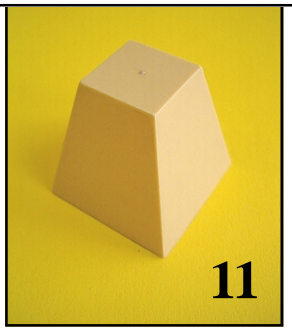

Prisme droit

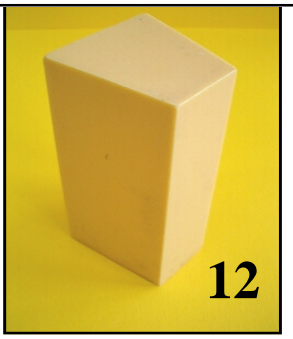

Cône droit

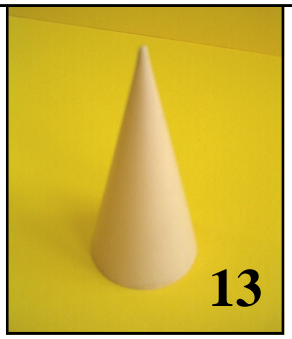

Octaèdre

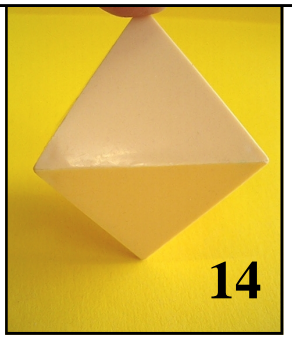

Tétraèdre + pyramide régulière

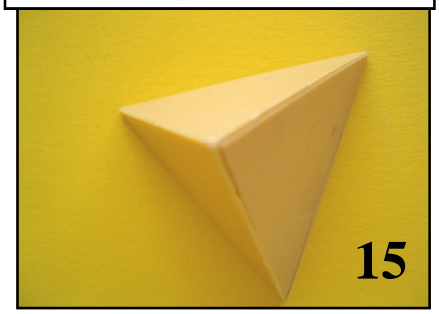

Prisme régulier tr. équilatéral

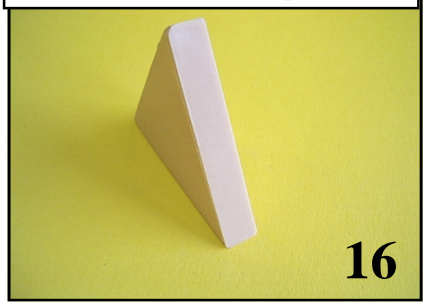

Prisme régulier hexagonal

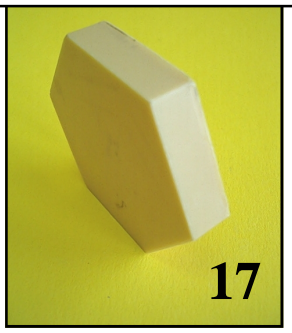

Solide ou non-polyèdre

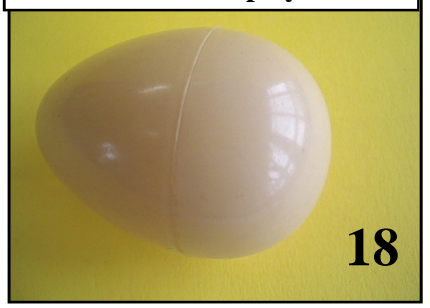

Solide ou non-polyèdre

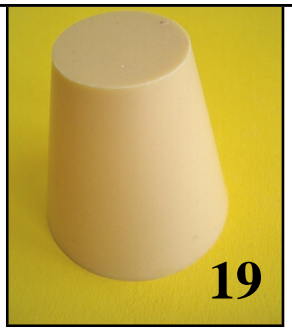

Prisme

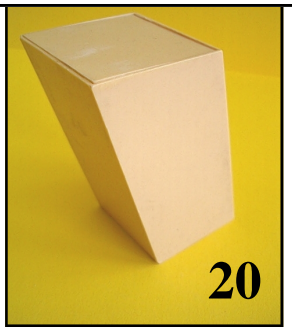

Cube + parallélépipède rectangle

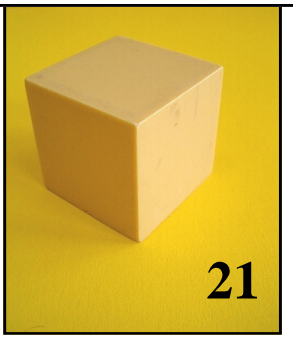

Cylindre droit

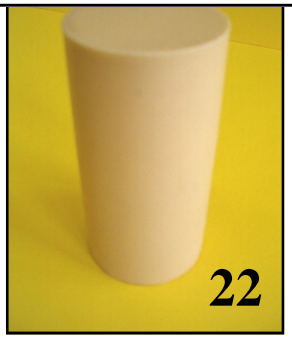

Prisme régulier pentagonal

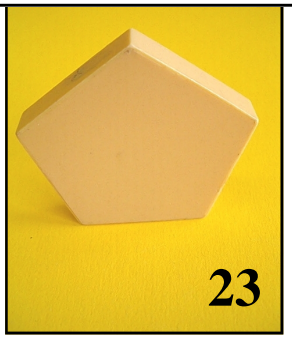

Sphère

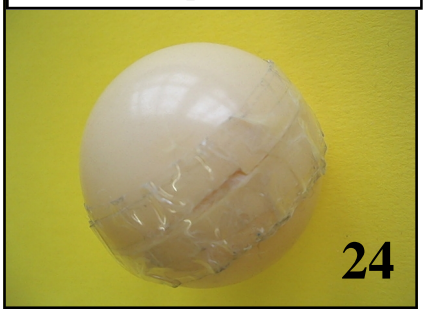

Dodécaèdre

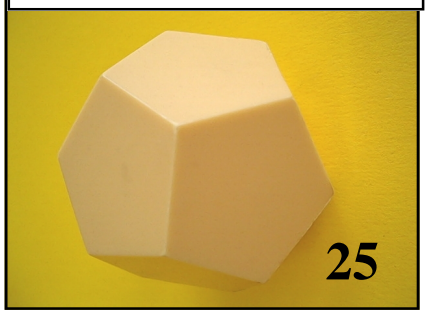

Pyramide à base carrée

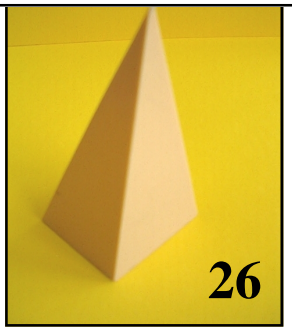

Prisme régulier hexagonal

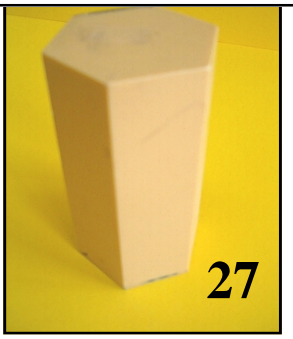

Prisme à base carrée

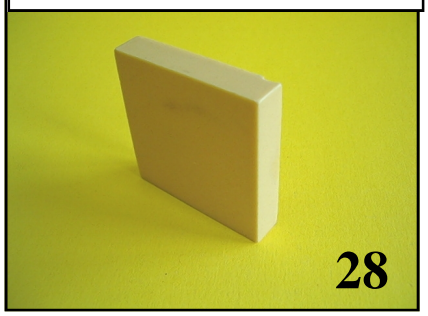

Demi-sphère

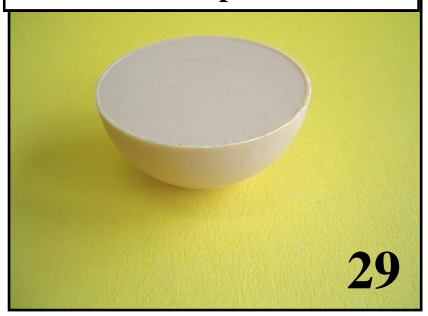

Cylindre droit

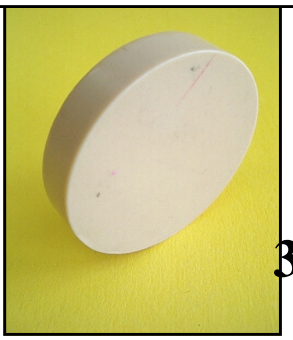